Name _____

Video Practice Tools Games

# Additional Practice 1-2
## Understand Whole-Number Place Value

### Another Look!

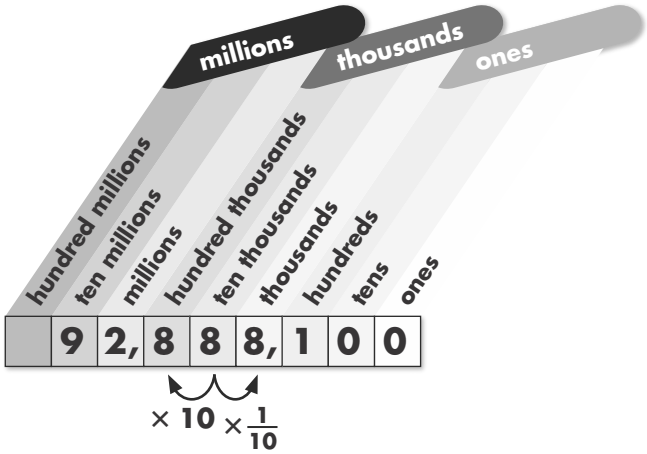

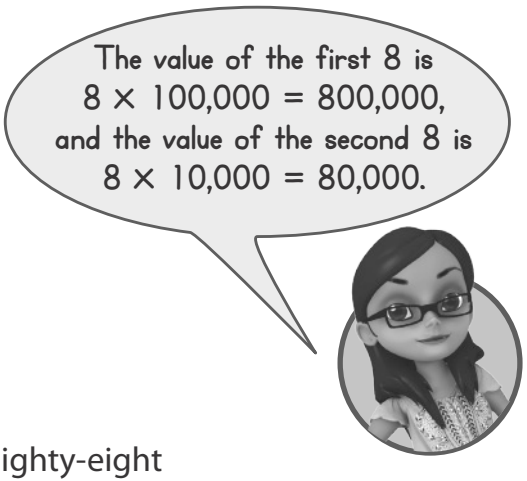

A place-value chart can help you write larger numbers. What are the various ways to write 92,888,100?

**Expanded form:** $(9 \times 10^7) + (2 \times 10^6) + (8 \times 10^5) + (8 \times 10^4) + (8 \times 10^3) + (1 \times 10^2)$

**Standard form:** 92,888,100

**Number name:** ninety-two million, eight hundred eighty-eight thousand, one hundred

**1.** Write 720,080 in expanded form with exponents.
$(7 \times 10^5) +$

**2.** Write the number name for 43,080,700.

---

In **3–5**, write the values of the given digits.

**3.** the 2s in 42,256

**4.** the 9s in 9,905,482

**5.** the 4s in 305,444

**6.** Write 12,430,000 in expanded form.

**7.** Write 337,060 in expanded form using exponents.

**8.** Write the number name for 3,1<u>5</u>2,308.
What is the value of the underlined digit?

**9.** Sue and Jonah chose numbers for a place-value game. Sue chose the number one hundred fifty-two thousand. Jonah chose five million for his number. Who chose the greater number? Explain.

**10.** **Higher Order Thinking** One day, total attendance at the state fair was 126,945. Round 126,945 to the nearest hundred thousand, nearest ten thousand, and nearest thousand. Which of these rounded amounts is closest to the actual attendance?

**11.**

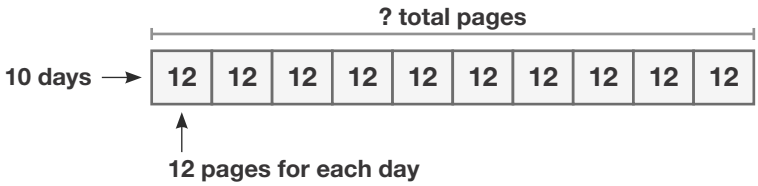

Maricko and her family went on a 10-day vacation. She read 12 pages in her book each day. How many total pages did she read while on vacation?

**12.** **Construct Arguments** Is the value of the first 5 in California's population 10 times as great as the value of the second 5? Explain.

**13.**

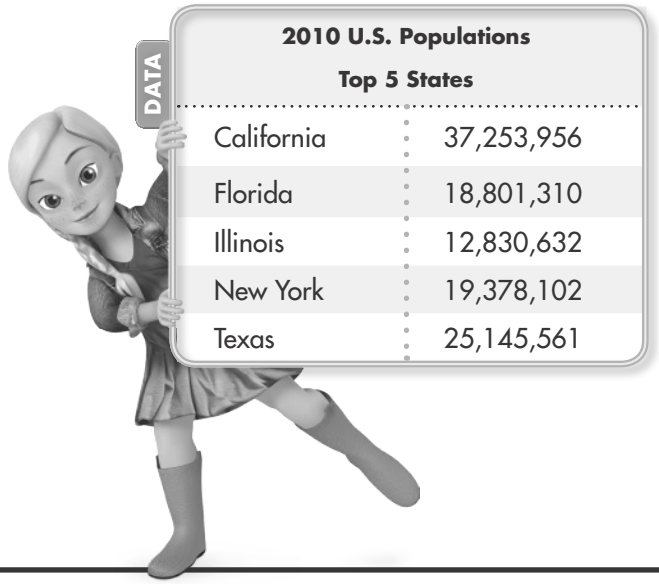

**Number Sense** Write the population of Florida in expanded form using exponents.

**2010 U.S. Populations**

**Top 5 States**

| | |
|---|---|
| California | 37,253,956 |
| Florida | 18,801,310 |
| Illinois | 12,830,632 |
| New York | 19,378,102 |
| Texas | 25,145,561 |

## Assessment Practice

**14.** Joseph says that in the number 9,999,999, all the digits have the same value.

**Part A**

Is Joseph correct? Explain.

**Part B**

Describe the relationship between the values of the digits in the number.


© by Savvas Learning Company LLC. 5